Name: _____

Angles on Circles (Part 2)

Central Angle	Inscribed Angle	Interior Vertical Angle	Exterior Angle
$central = arc$	$2(inscribed) = arc$	$2(interior) = arc_1 + arc_2$	$2(exterior) = arc_1 - arc_2$

1.

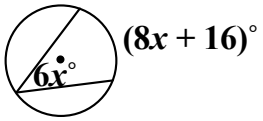

2.

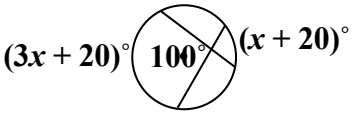

3.

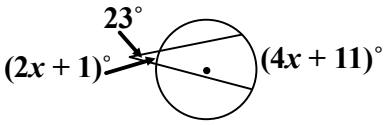

4.

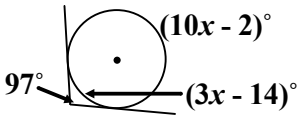

5.

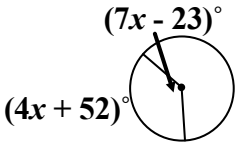

6.

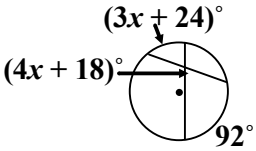

7.

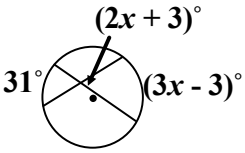

8.

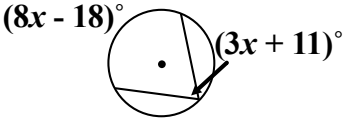

9.

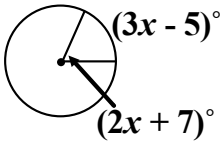

10.

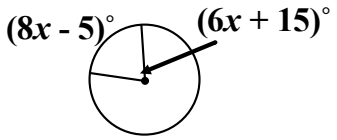

11.

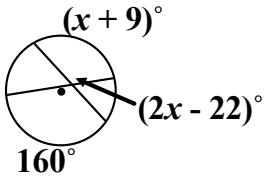

12.

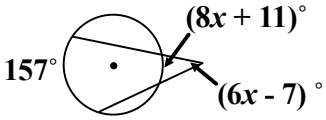

13.

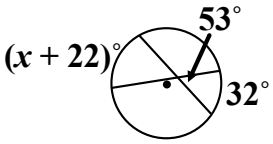

14.

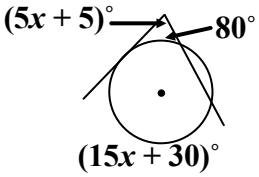

15.

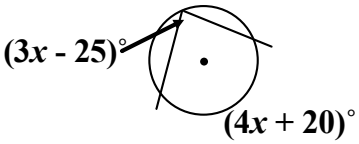

16.

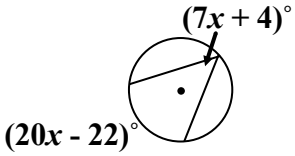

17.

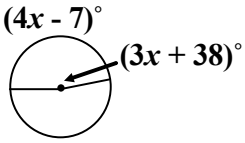

18.

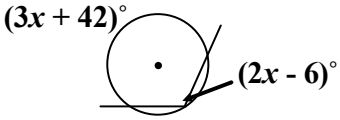

19.

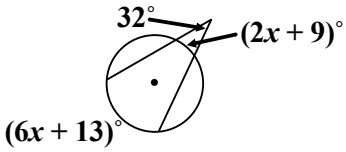

20.

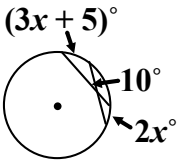

21.

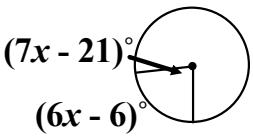